Name _____

8.2.4 (Waves) Tier 2 Intervention

1. Draw a transverse wave.

2.

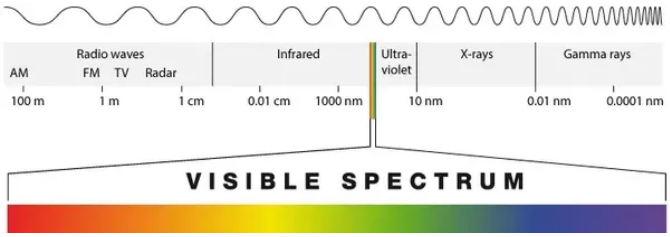

Which wave on the electromagnetic spectrum has the MOST energy?

3. Would a wave with high amplitude have **high** or **low** energy?

4. Draw a longitudinal wave.

5.

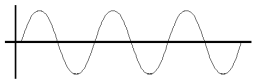

Draw a wave with more ENERGY than the one pictured below.

Name _____

8.2.4 (Waves) Tier 2 Intervention

1. Draw a transverse wave.

2.

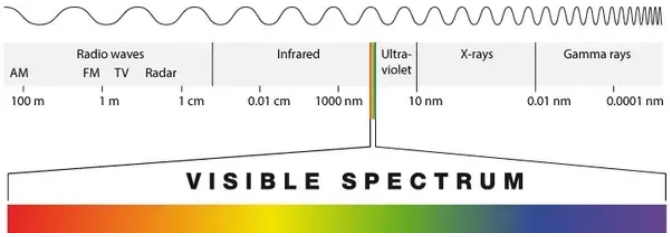

Which wave on the electromagnetic spectrum has the MOST energy?

3. Would a wave with high amplitude have **high** or **low** energy?

4. Draw a longitudinal wave.

5.

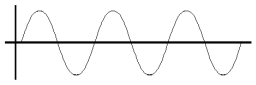

Draw a wave with more ENERGY than the one pictured below.