Name(s):_____

CALIFORNIA ACADEMY OF SCIENCES

Mapping Mockingbirds

Student Worksheet

All four species of **Galápagos mockingbirds** are *endemic* to the archipelago, meaning they are native the islands and found nowhere else in the world. But exactly which islands do they inhabit, and how are they related to one another?

Your task is to map both the *geographic distribution* and the *evolutionary relationships* of the Galápagos mockingbirds. To solve this puzzle, use information from the List of Clues. Listen to instructions for help with color-coding your map and completing the family tree.

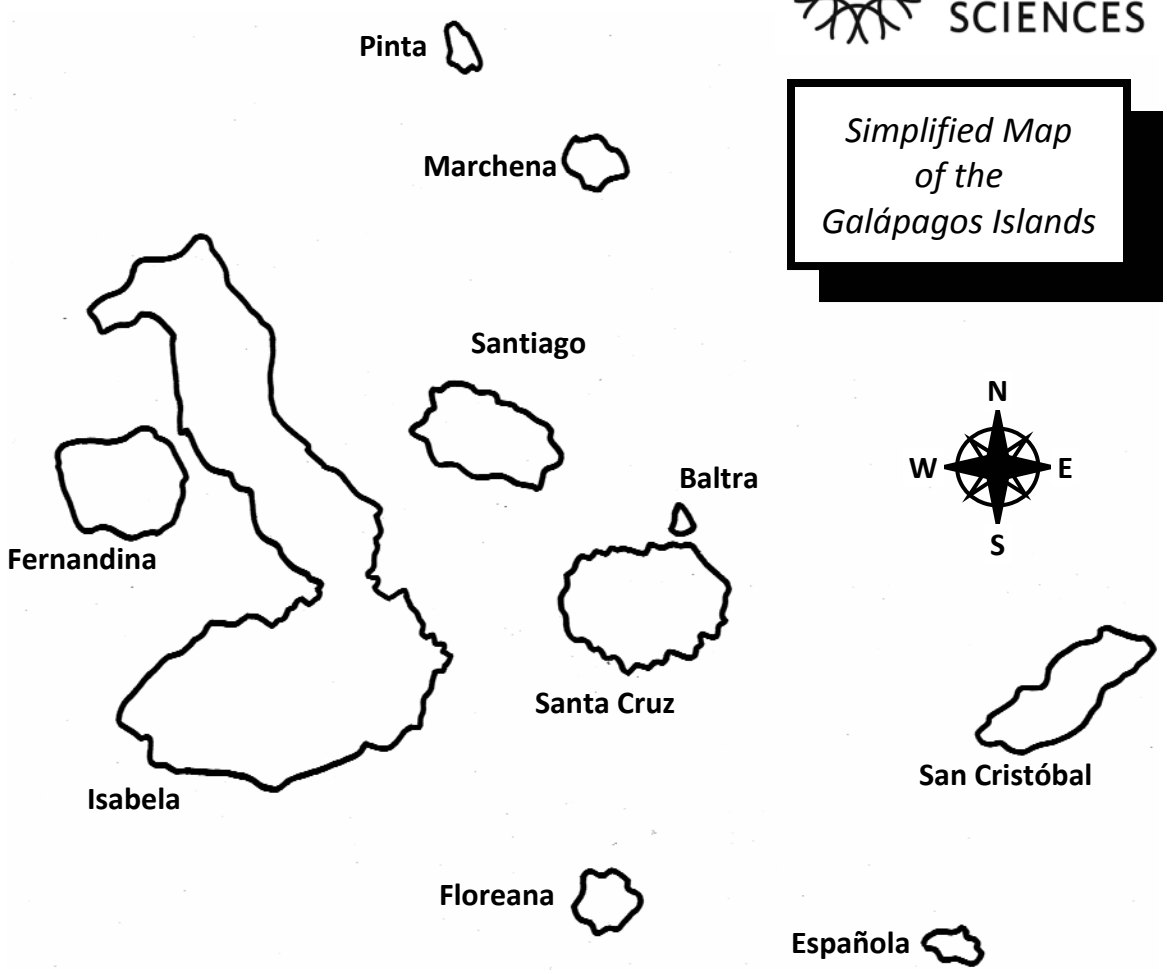

Simplified Map of the Galápagos Islands

Image Key	Name of Mockingbird Species	Notes
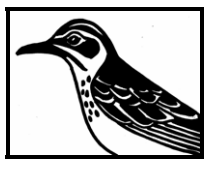	Scientific:_____ Common:_____	
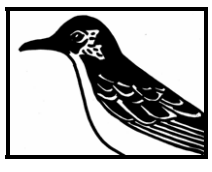	Scientific:_____ Common:_____	
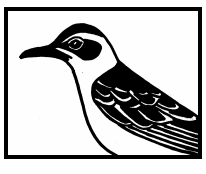	Scientific:_____ Common:_____	
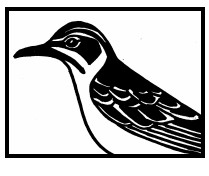	Scientific:_____ Common:_____	

Family Tree of the Galápagos Mockingbirds

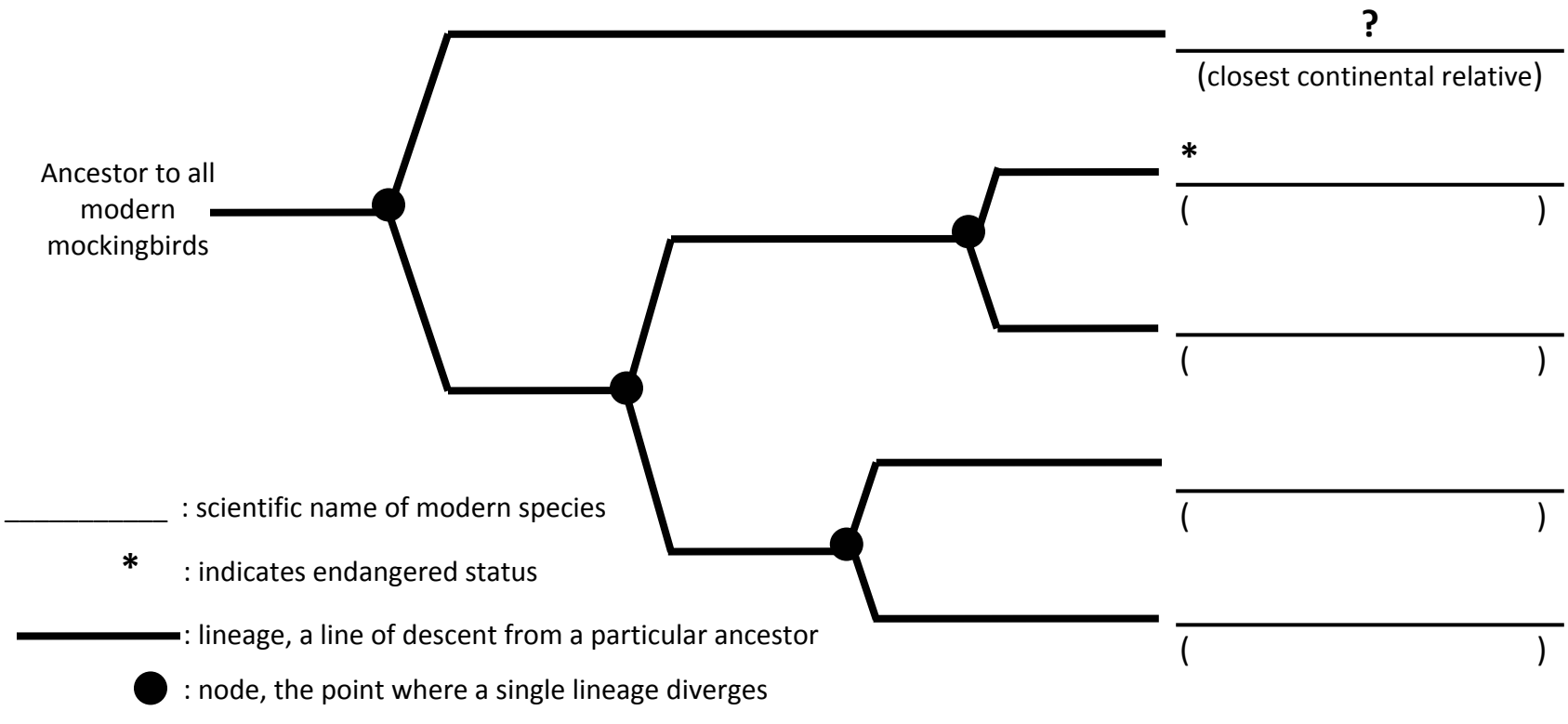

Genus *Nesomimus*